Spring and Neap Tides

Name_____ Class_____

1.

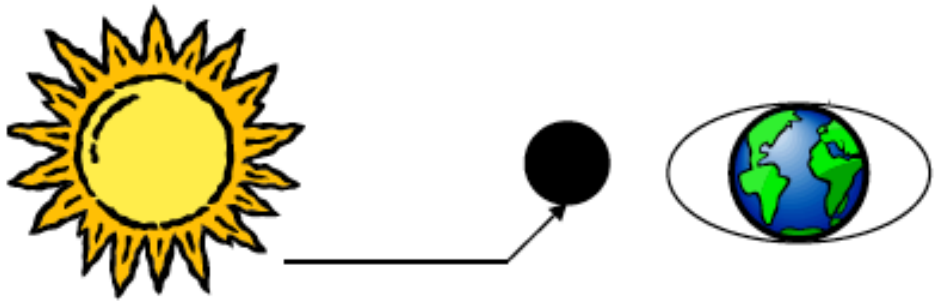

Spring or Neap Tide? (Circle) How do you know? _____

Color in the tides with a blue pencil. During what moon phase does this type of tide occur?

1.

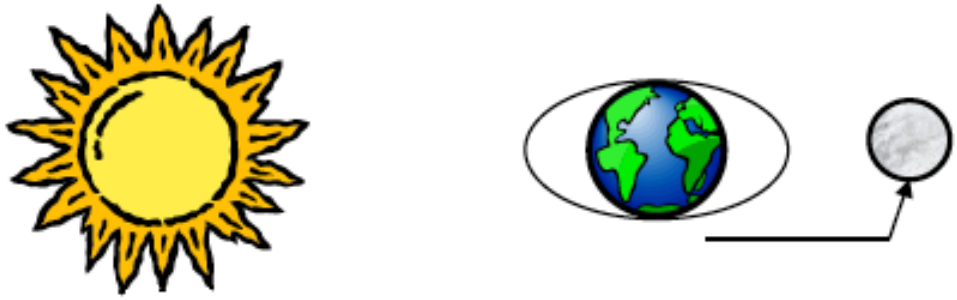

Spring or Neap Tide? (Circle) How do you know? _____

Color in the tides with a blue pencil. During what moon phase does this type of tide occur?

1.

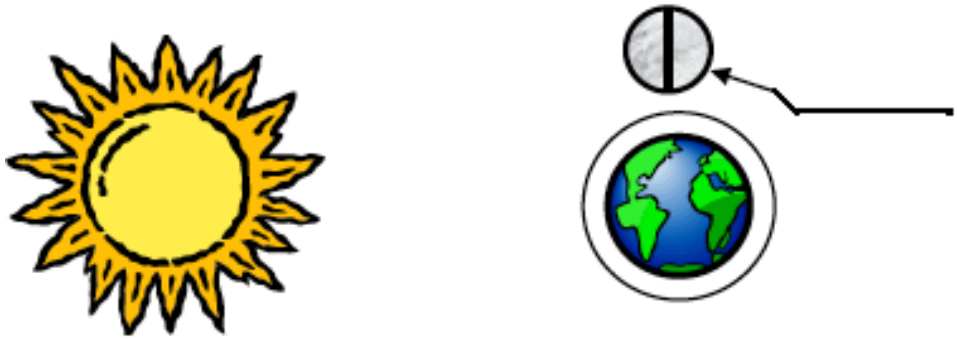

Spring or Neap Tide? (Circle) How do you know? _____

Color in the tides with a blue pencil. During what moon phase does this type of tide occur?

1.

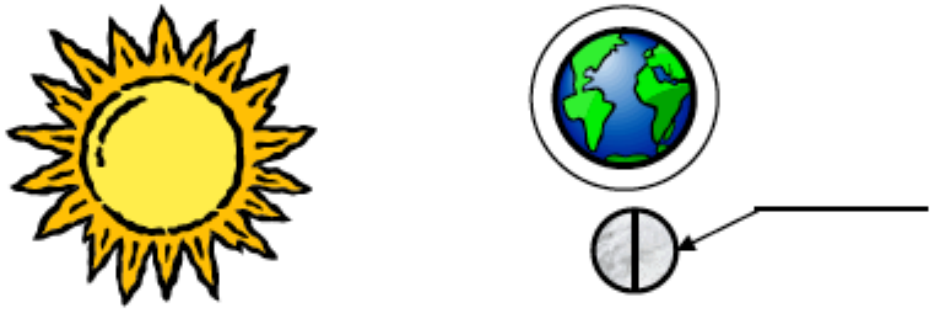

Spring or Neap Tide? (Circle) How do you know? _____

Color in the tides with a blue pencil. During what moon phase does this type of tide occur?

© Copyright 2011. M. J. Krech. All rights reserved.